Which has more?

Count and compare. Then answer the question.

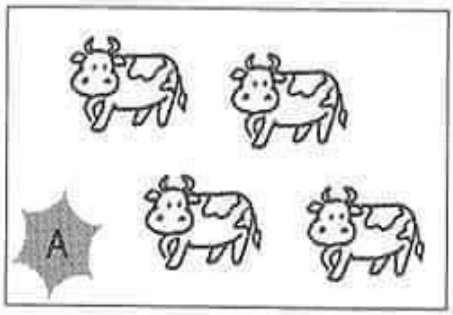

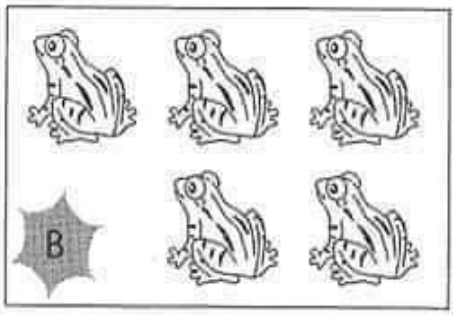

Which set has more? _____

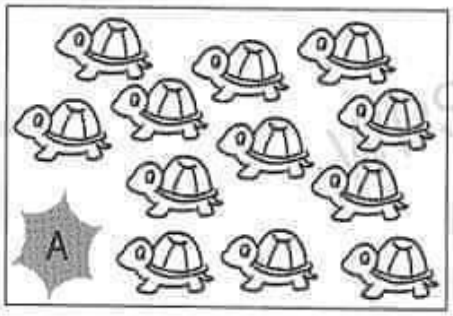

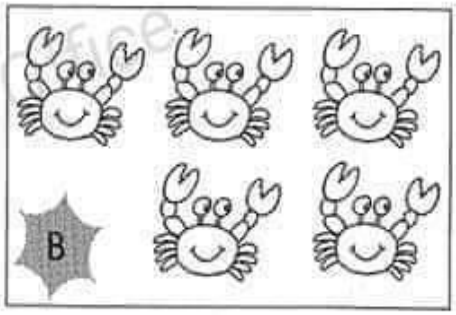

Which set has more? _____

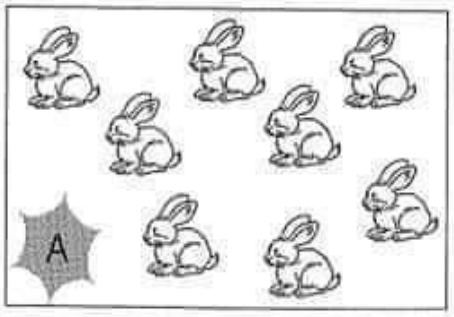

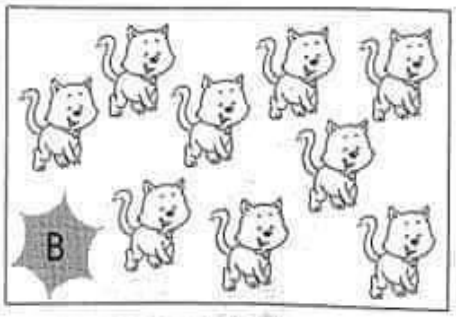

Which set has more? _____